



Name: \_\_\_\_\_

## Spring 2 homework

Yr1: Count 20-50 in groups of 10 and 1's



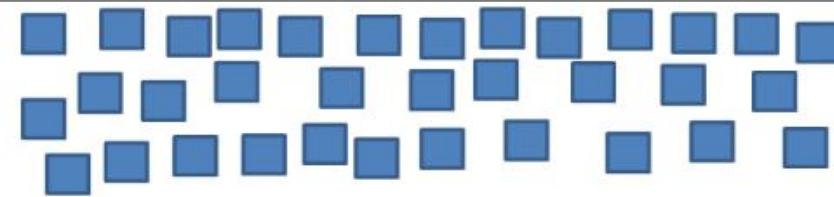
How many?



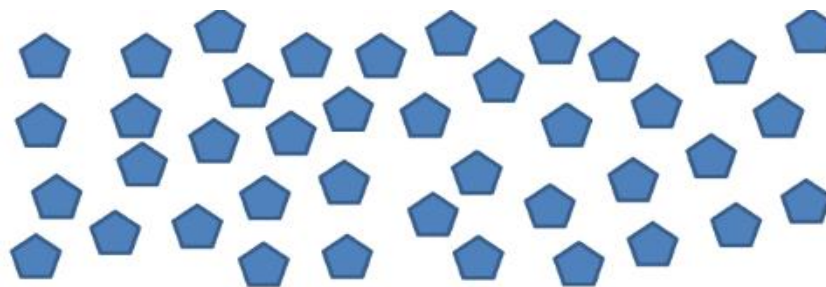
How many?




How many?



How many?



How many?



How many?